Count objects to 100 by making 10s

1

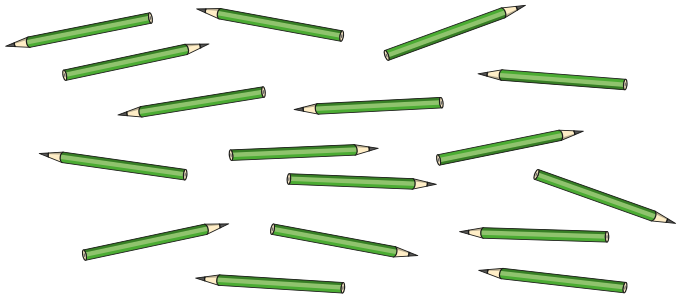

a) How many pencils are there?

b)

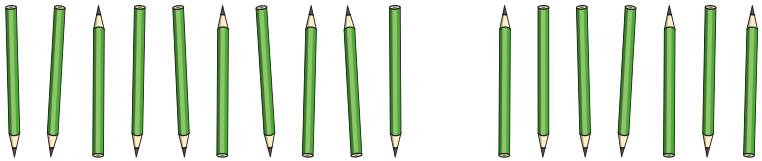

How many pencils are there?

Which pencils were easier to count?

2

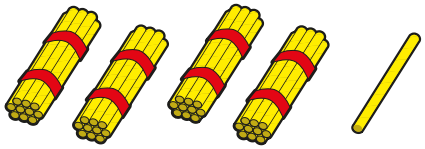

a) How many straws are there?

b)

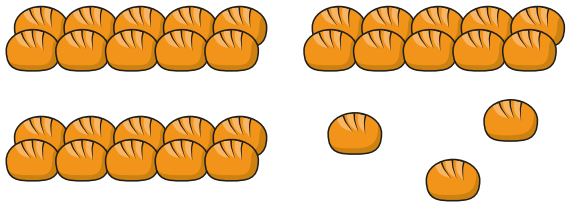

How many bread rolls are there?

c)

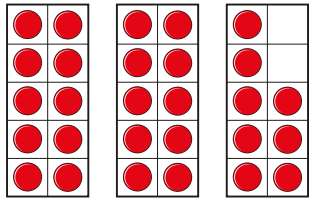

How many counters are there?

How did you count each set of objects?

3 What numbers are shown?

a)

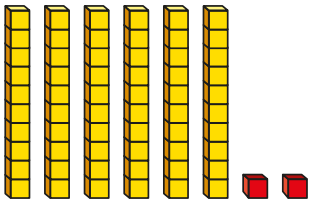

b)

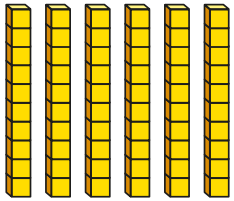

4 Use base 10 to make each number.

Draw your answers.

a) 45

b) 62

© White Rose Maths 2022

c)

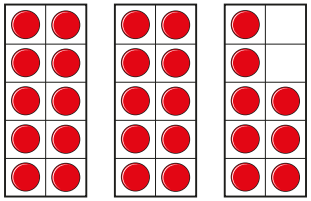

How many counters are there?

How did you count each set of objects?

3 What numbers are shown?

a)

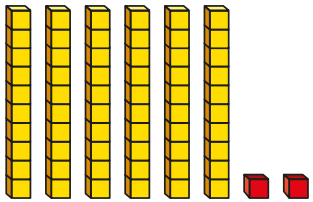

b)

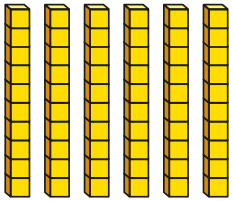

4 Use base 10 to make each number.

Draw your answers.

a) 45

b) 62

5

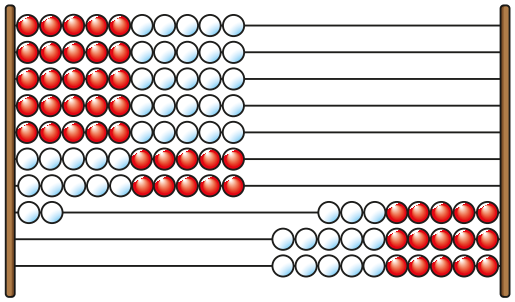

What number is shown?

6

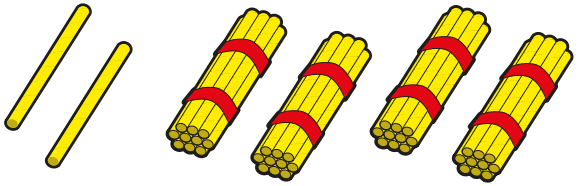

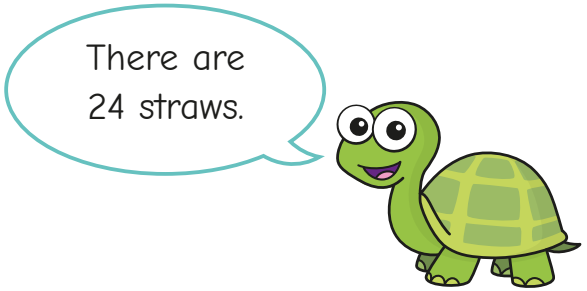

Tiny is counting straws.

Do you agree with Tiny?

Why?

© White Rose Maths 2022